Functional Skills Mathematics (4748) Entry 1 Sample Assessment

www.cityandguilds.com
July 2022
Version 1.0

Candidate's paper – Non-calculator

Party Planning

Time allowed – 25 minutes

Marks: 8

Name: _____

City & Guilds Enrolment Number: _____

Date of registration: _____

Date of assessment:_____

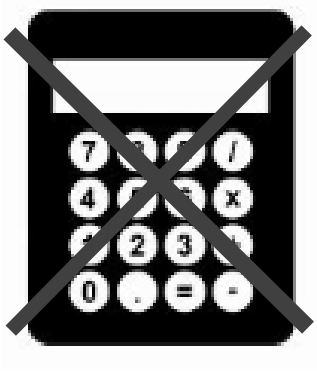

You will need

- a pen with black or blue ink
- a pencil
- a rubber
- a ruler

You may use a dictionary.

You must **not** use a calculator.

Instructions

- Read each question carefully.
- Answer **all** the questions.

Candidate's declaration:

I confirm that this assessment is my own work.

Candidate's signature _____

Date _____

Non-calculator paper

There are **8** marks available.

You must **not** use a calculator.

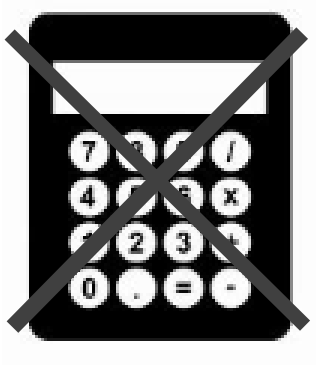

Q1 What is **6 add 11?**

…… **1 mark**

Q2 Work out 18 – 14 =

…… **1 mark**

Q3

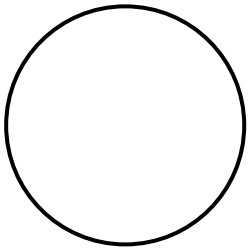

What is the name of this shape?

…… **1 mark**

Q4 How many months are there in one year?

…… **months** **1 mark**

Q5

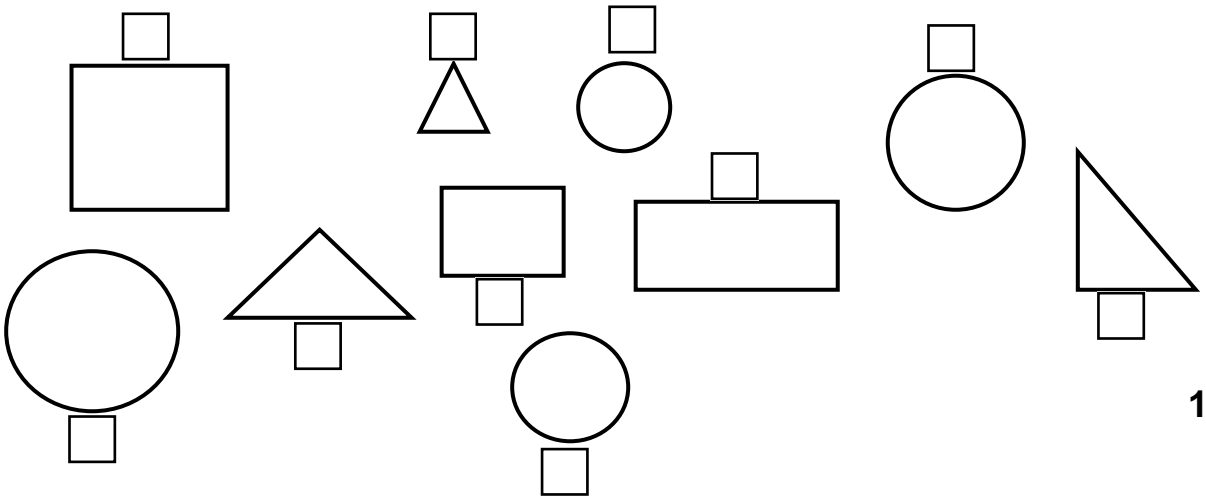

Tick all the triangles.

1 mark

Q6 A man invites 20 guests to a party. 4 of the guests said they cannot go.

How many guests should be at the party?

…… **guests** **1 mark**

Q7 A woman needs to buy a pack of party bags.
She checks the prices on a website.

She writes down the prices of the packs of party bags in order starting with the **most expensive**.

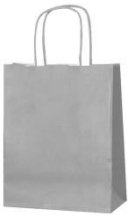

£20

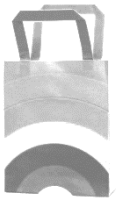

£14

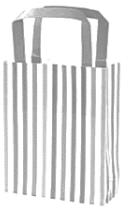

£17

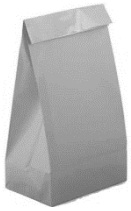

£8

What does she write?

£…… **£**…… **£**…….. **£**…… **1 mark**

Q8 A man buys a birthday cake which costs £13.
He uses a twenty pound note to pay for the cake.

He works out he should get £7 change.

£20 – £13 = £7

Show how he can check his answer.

Show your check here

1 mark

Total marks: 8

End of non-calculator paper

Published by City & Guilds
5-6 Giltspur Street
London
EC1A 9DE
www.cityandguilds.com

City & Guilds is a registered charity established to promote education and training

Functional Skills Mathematics (4748) Entry 1 Sample Assessment

www.cityandguilds.com
July 2022
Version 1.0

Candidate's paper – Calculator allowed

Party Planning

Time allowed – 65 minutes

Marks: 24

Name: _____

City & Guilds Enrolment Number: _____

Date of registration: _____

Date of assessment: _____

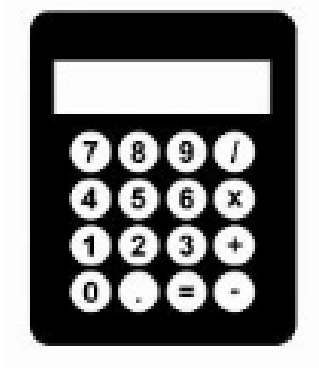

You will need

- a calculator
- a pen with black or blue ink
- a pencil
- a rubber
- a ruler.

You may use a dictionary.

Instructions

- Read each question carefully.
- Answer **all** the questions.

Candidate's declaration:

I confirm that this assessment is my own work.

Candidate's signature _____

Date _____

Calculator paper

There are **24** marks available.

You may use a calculator.

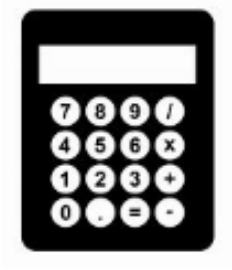

Q1

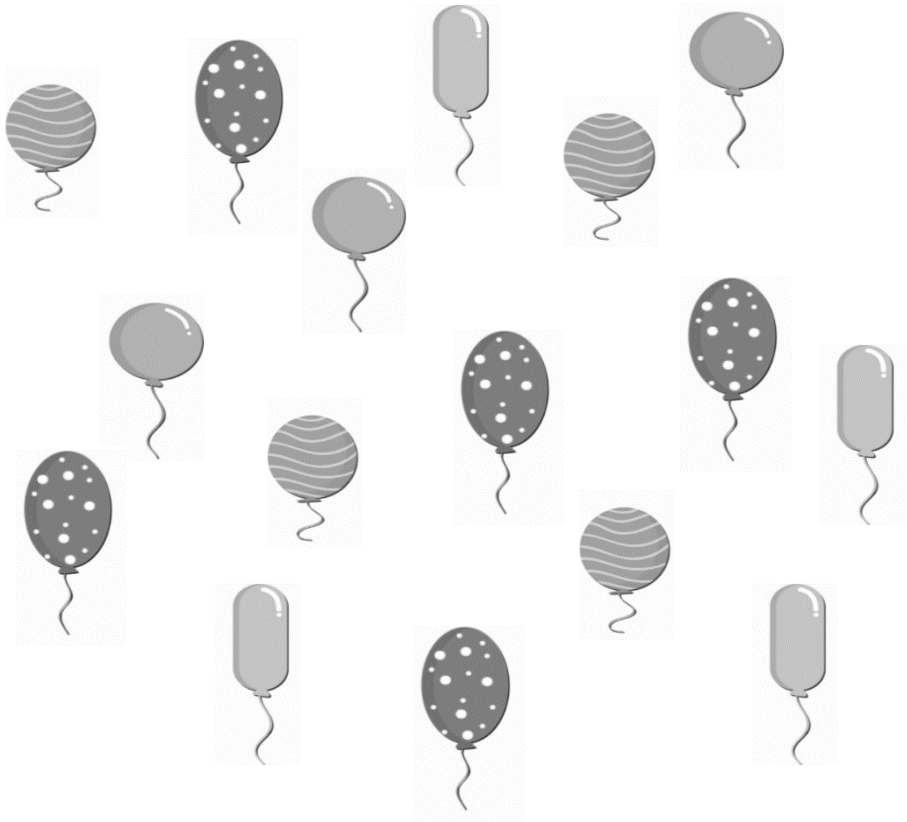

Count the balloons.

How many balloons are there?

…….. **balloons** **1 mark**

Q2

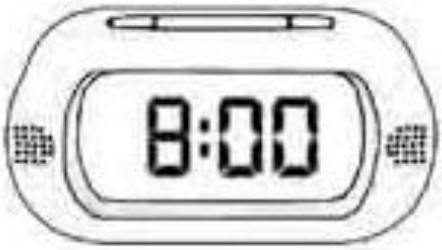

What time does the clock show?

…… **1 mark**

Q3

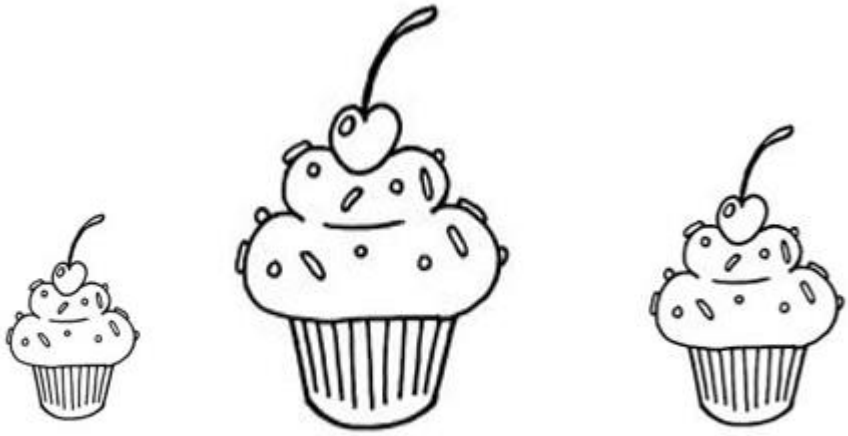

Cake X **Cake Y** **Cake Z**

Which one of the following statements is true?
Tick one.

A Cake X is bigger than Cake Y. ☐

B Cake Y is smaller than Cake Z. ☐

C Cake Y is bigger than Cake X. ☐

D Cake Z is smaller than Cake X. ☐

1 mark

Q4 A party planner gets this booking for a dinner party for 16 people.

Mains	**Dessert**
5 Meat	7 Apple pie
9 Fish	4 Ice-cream
2 Vegetarian	5 Fruit salad

He starts to make a tally chart to check the orders for the **Mains**.

Meat	𝍸
Fish	
Vegetarian	

a Complete the tally chart.

3 marks

A chef needs to order the meat and fish three days **before** the dinner party on Saturday.

b On what day should he order the meat and fish?

…… **1 mark**

Q5 The party planner will buy the desserts.
These are the costs for the desserts she needs.

Dessert	Cost
7 Apple pies	£7
4 Ice-creams	£4
5 Fruit salads	£5

She has these notes and coins.

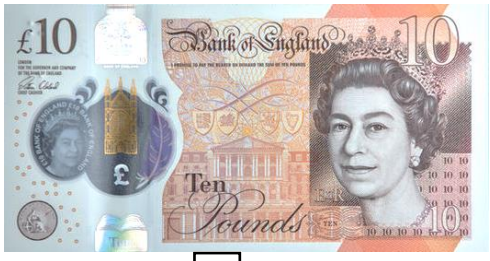

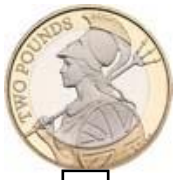

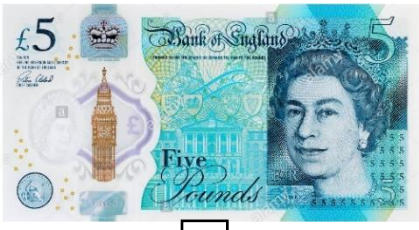

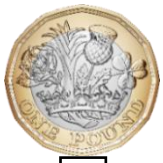

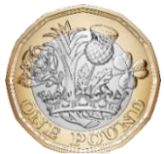

a Tick the coins and notes to pay for the order.

3 marks

b How much money will she have left over?
Give units with your answer.

……...

2 marks

Q6

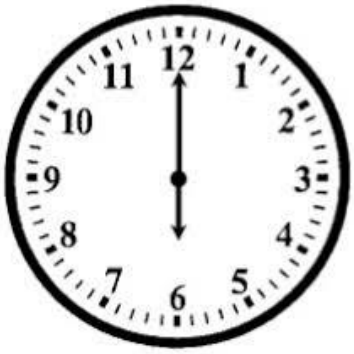

The chef asks the waiter to set the table at 6 o'clock.

The waiter checks his watch.

a Should he start setting the table now?
Give a reason for your answer.

Yes/No ……

Reason……

……

2 marks

The dinner party is for 16 people.
The party planner starts to draw a seating plan.

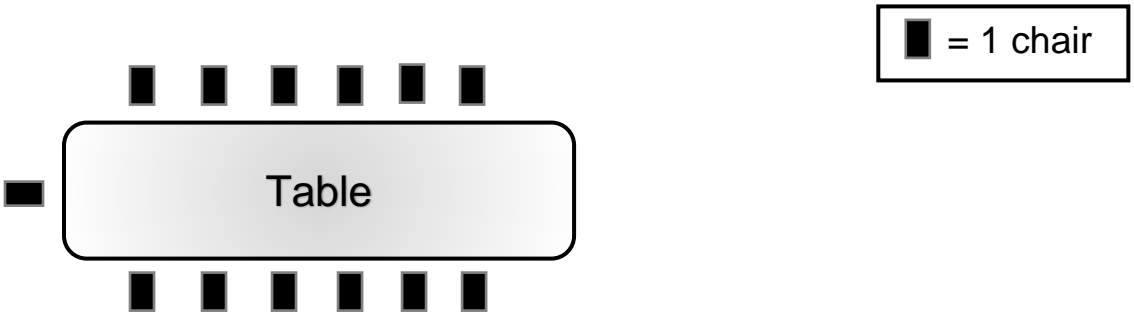

b How many more chairs are needed?

…… **2 marks**

The chef wants the place settings to look like this.

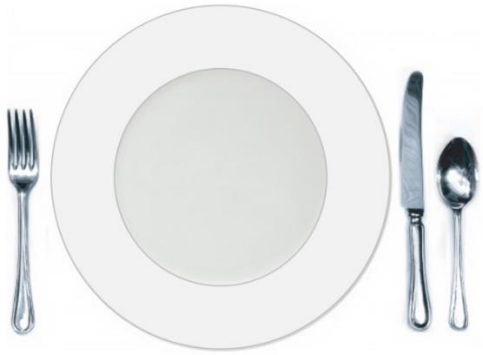

c Finish this sentence.

The waiter must put the knife on the …… side of the plate.

1 mark

Q7 The party planner's next booking is for 13 people at a leisure centre. The customer wants the **largest room** that will hold 13 people.

There are four rooms to choose from.

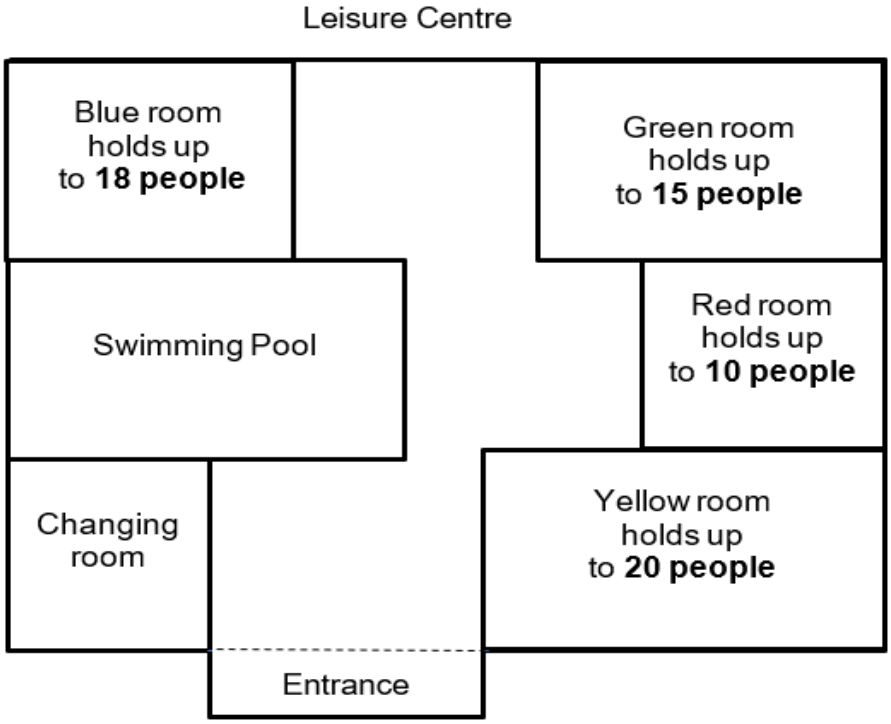

a Which room should the party planner book?

……room **2 marks**

The party will start at 3 o'clock.

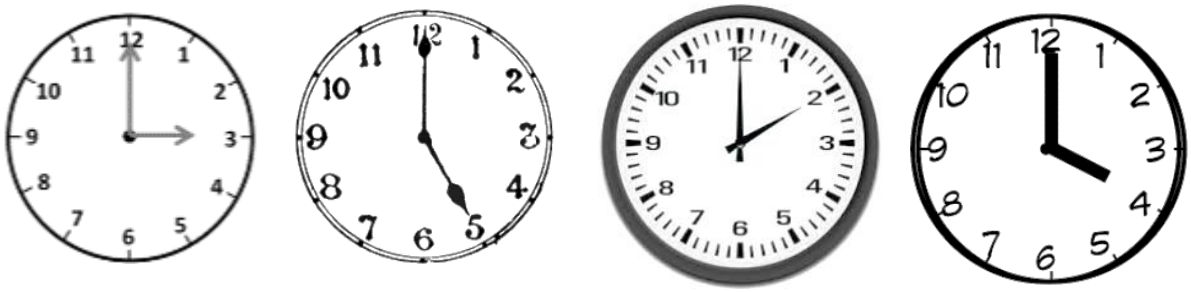

A **B** **C** **D**

b Which of these clocks shows the time the party will start? **Tick one**.

1 mark

The customer needs to write directions on the party invitations to say where the Leisure Centre is.

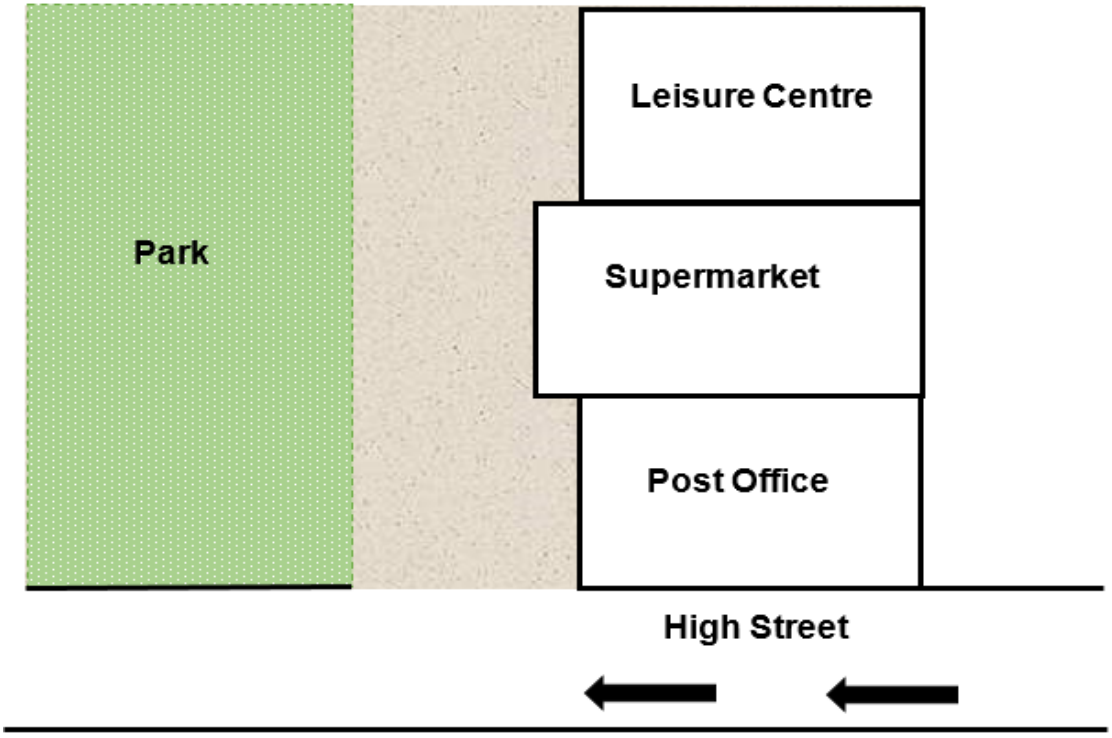

c Use the map to finish this sentence.

Walk along the High Street, turn right at the Post Office and the

Leisure Centre is…….

1 mark

Q8 The party planner needs to pay for the hire of the room for 13 people.

She must pay **one pound** for **each** person going to the party.

a How much must she pay to hire the room?

£…… **1 mark**

She uses this note to pay for the hire of the room.

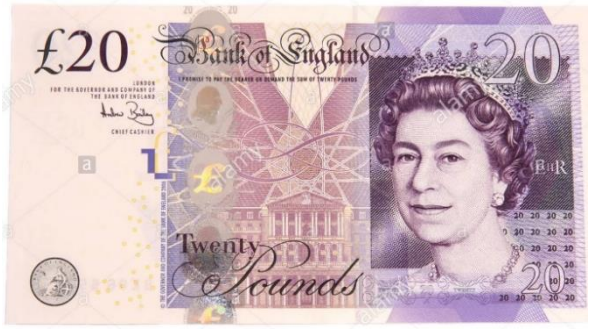

b Which of these notes and coins should she get in her change? **Tick them**.

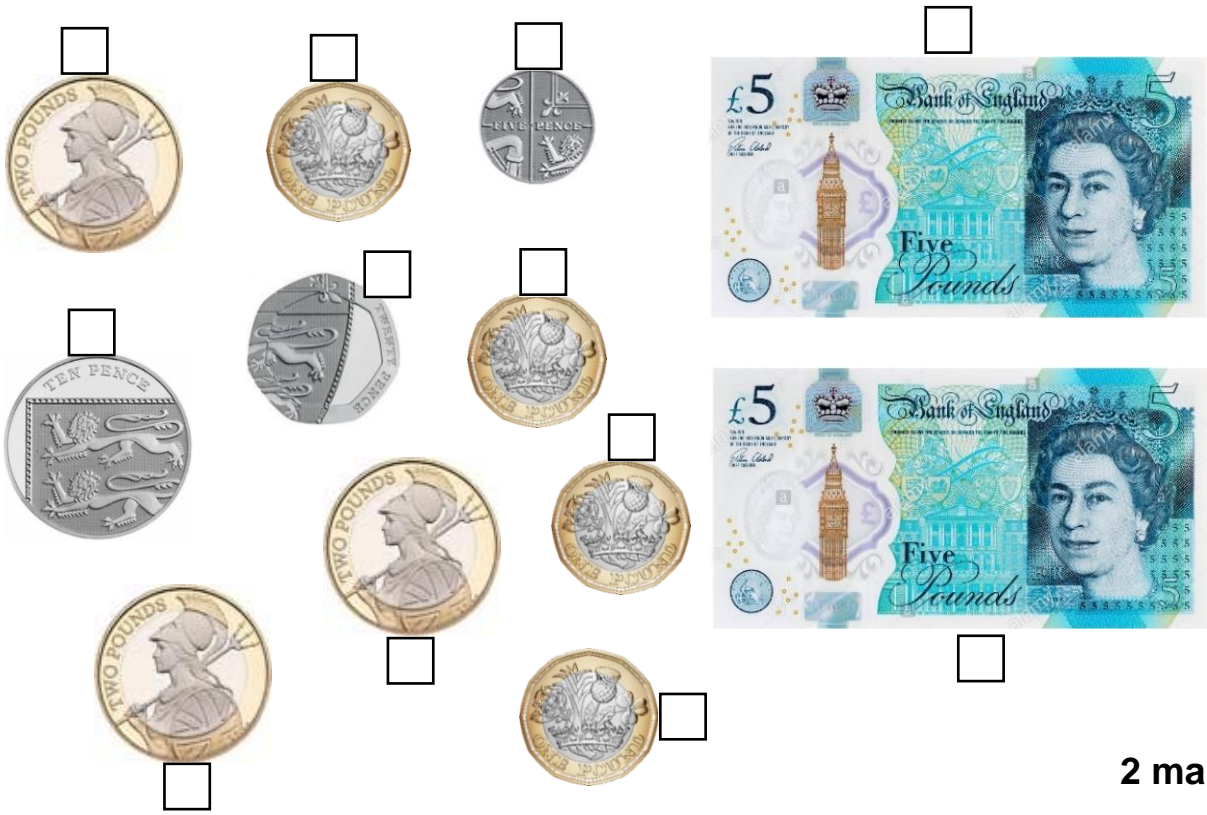

2 marks

End of calculator paper

Published by City & Guilds
5-6 Giltspur Street
London
EC1A 9DE
www.cityandguilds.com

City & Guilds is a registered charity established to promote education and training